AP Human Geography Summer Assignment

Please locate/label/shade the following list of items on the appropriate maps and complete Country Profiles. You will ***turn this in at the end of the second full week of school***.

I.

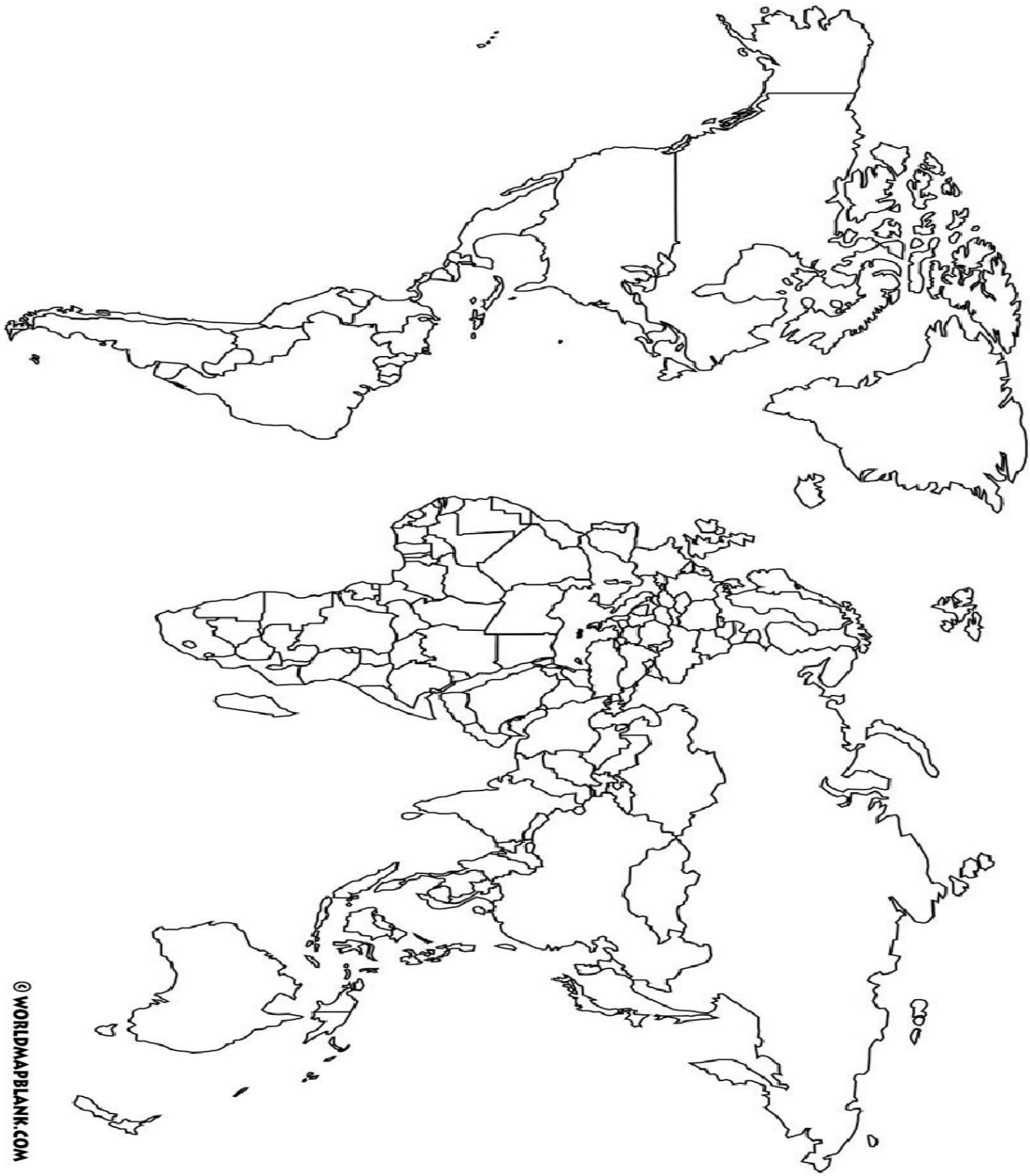

- Using different colors shade the following regions on the **WORLD MAP #1**:

East Asia **Southeast Asia** **Central Asia** **Southwest Asia**	**South Asia** **North Africa** **East Africa** **Southern Africa**	**Central Africa** **Western Africa** **Western Europe** **Eastern Europe**	**North America** **South America** **Central America**	**Caribbean** **Oceania**

- List **five (5)** countries in each of the following regions.

East Asia	**Southeast Asia**	**Central Asia**	**Southwest Asia**	**South Asia**
North Africa	**East Africa**	**Southern Africa**	**Central Africa**	**Western Africa**
Western Europe	**Eastern Europe**	**North America**	**South America**	**Central America**
Caribbean	**Oceania**			

- Locate and label each of the countries above on the appropriate **REGIONAL MAPS**.

World Map #1

Regional Map: ASIA

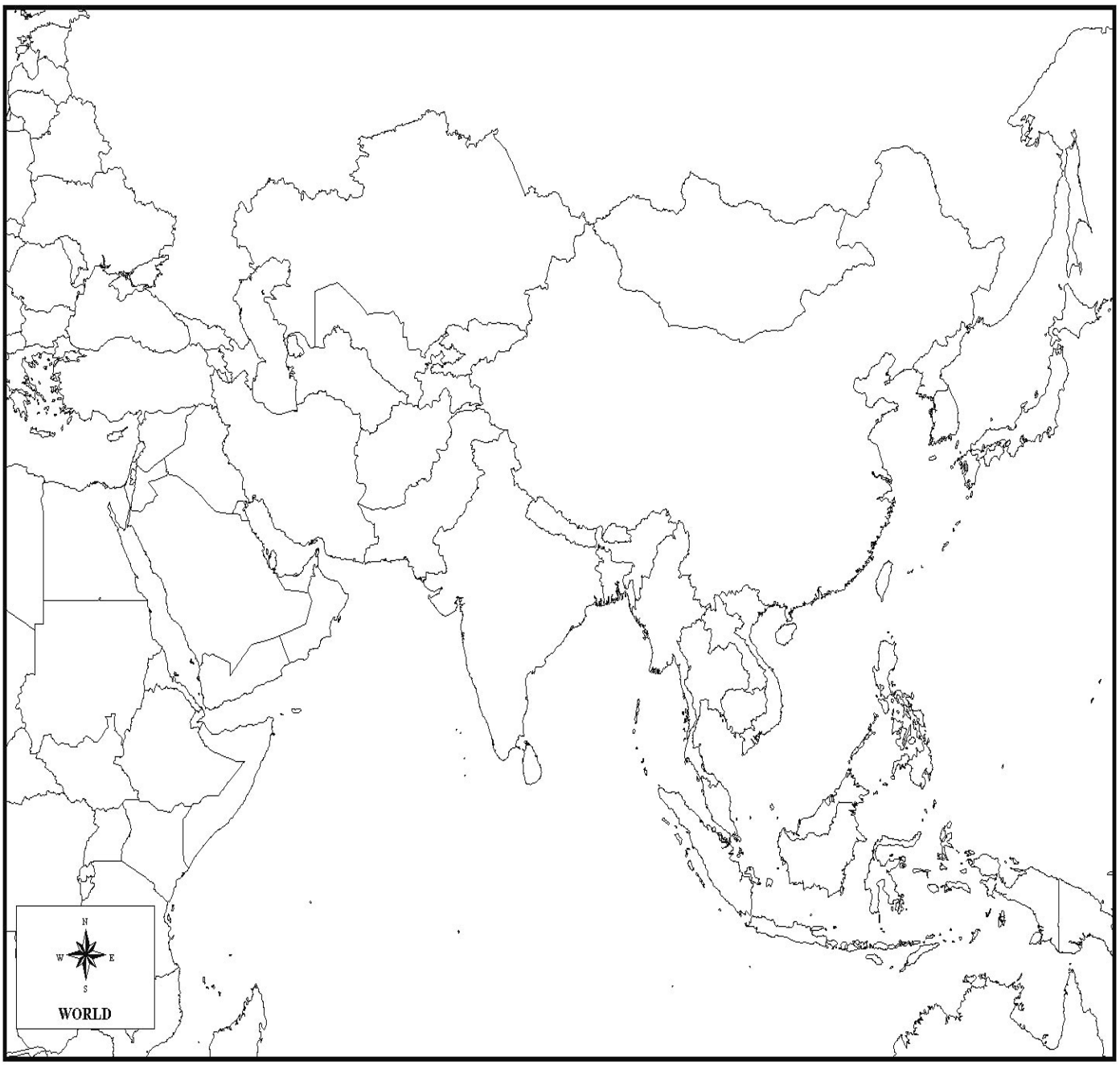

Regional Map: AFRICA

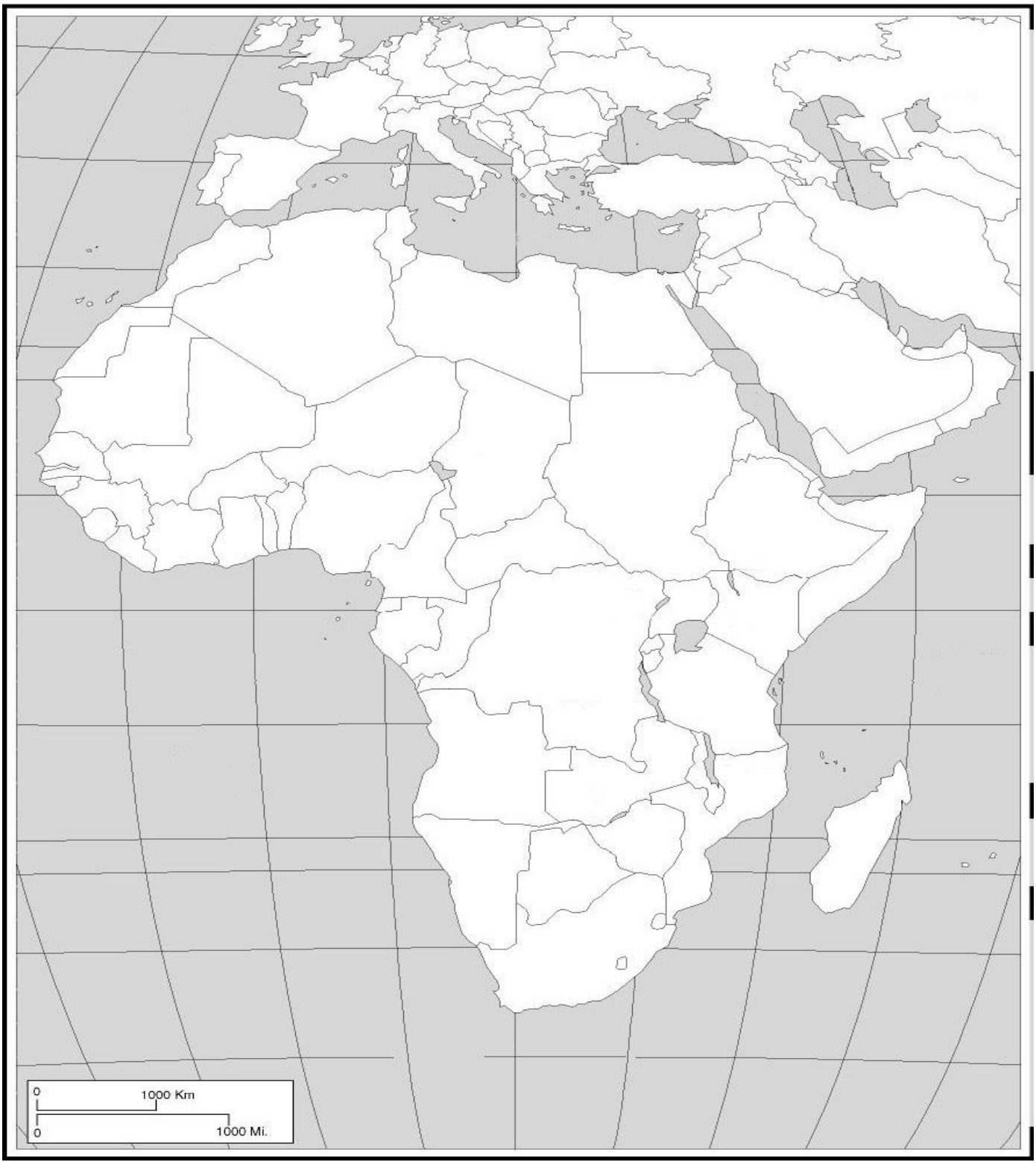

Regional Map: EUROPE

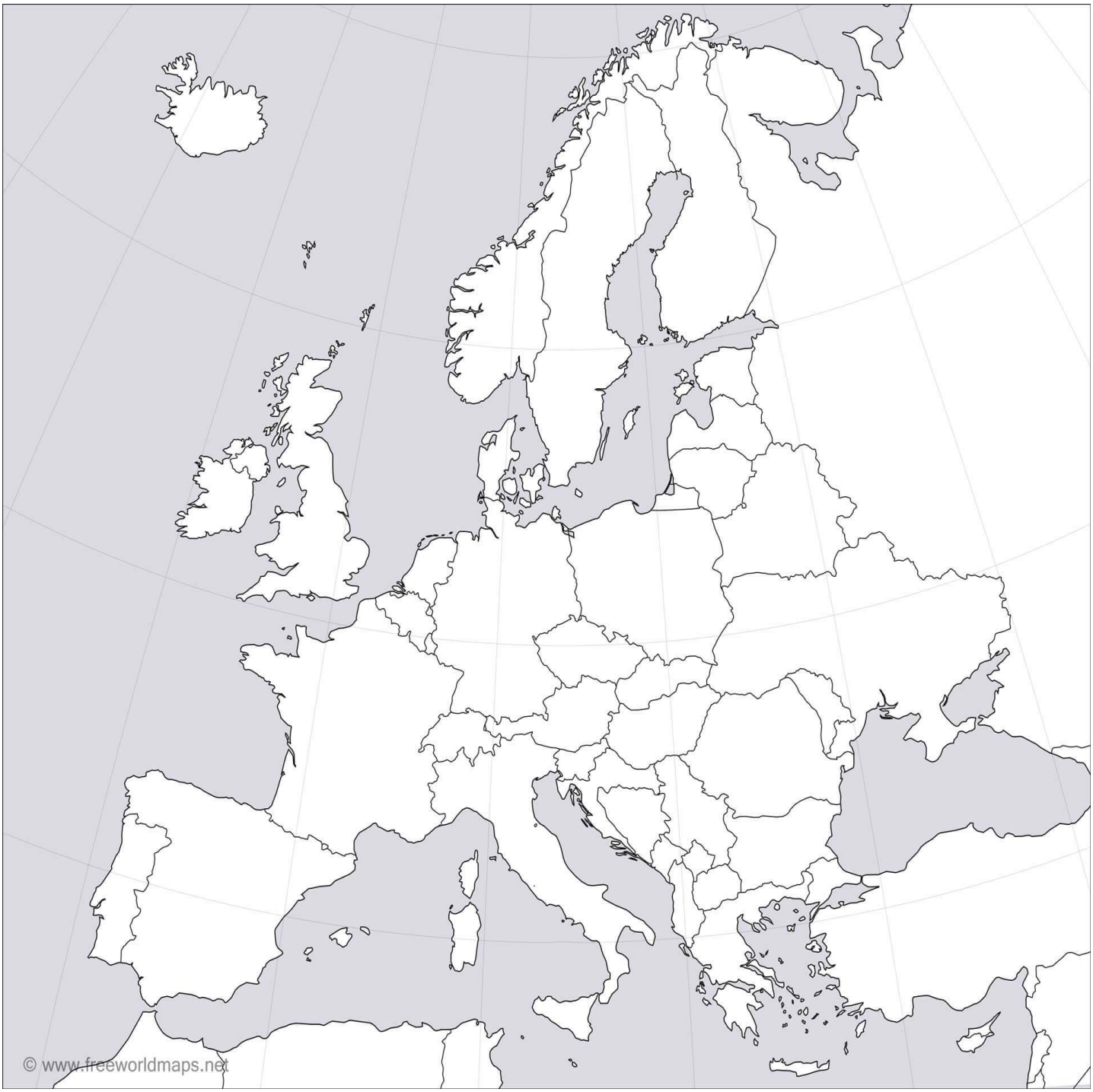

Regional Map: NORTH AMERICA

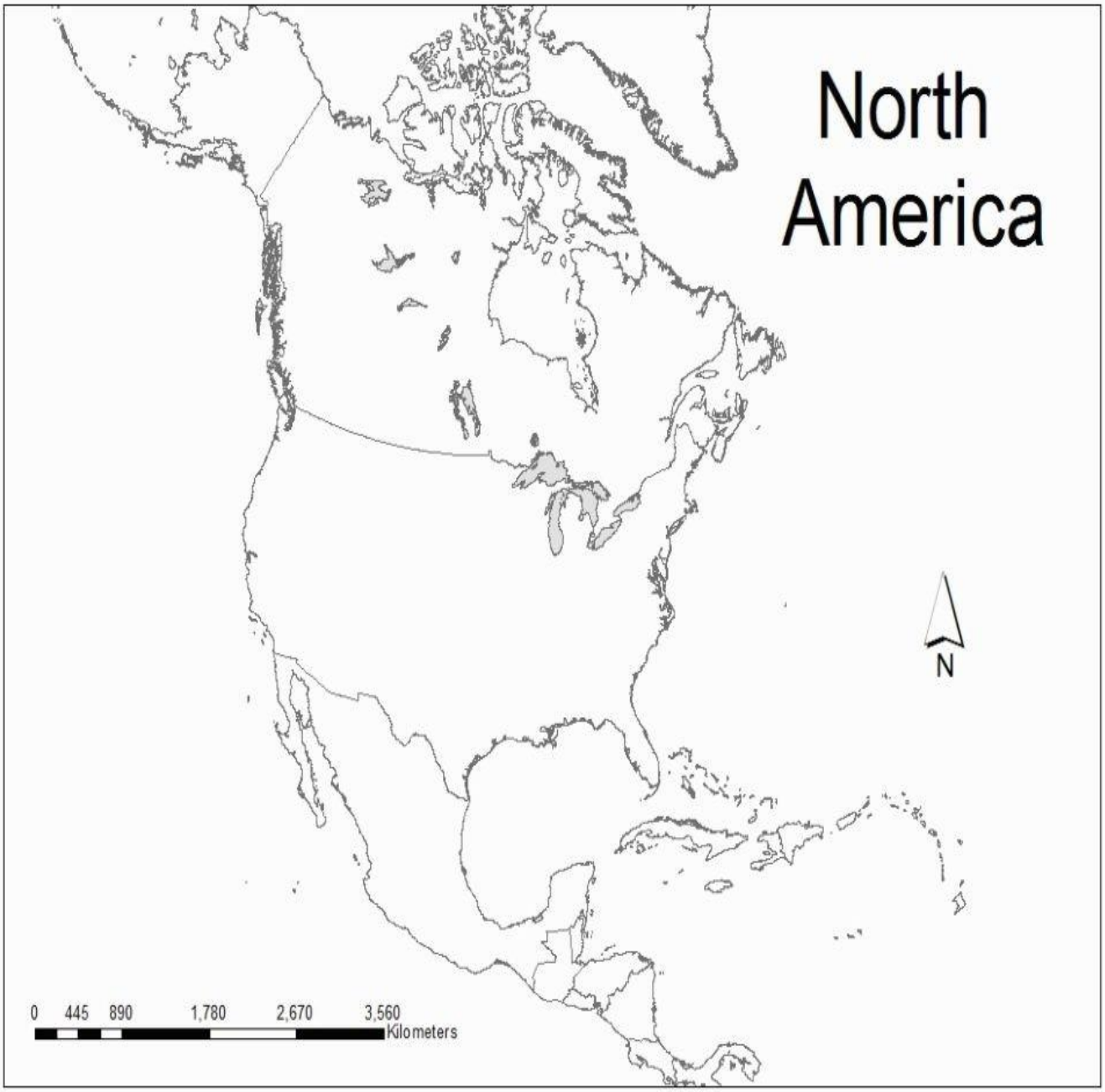

Regional Map: SOUTH AMERICA

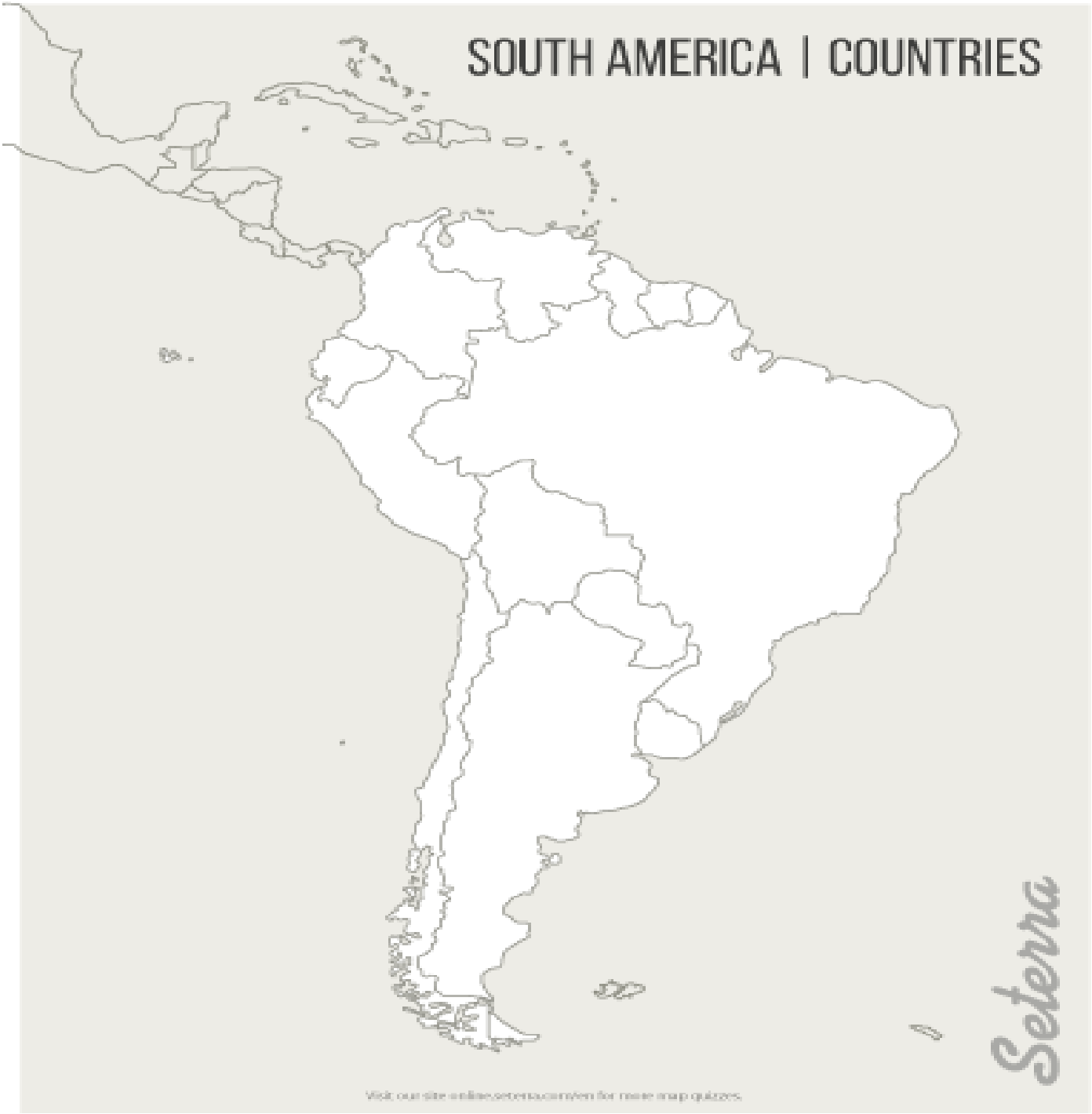

Regional Map: CENTRAL AMERICA and CARIBBEAN

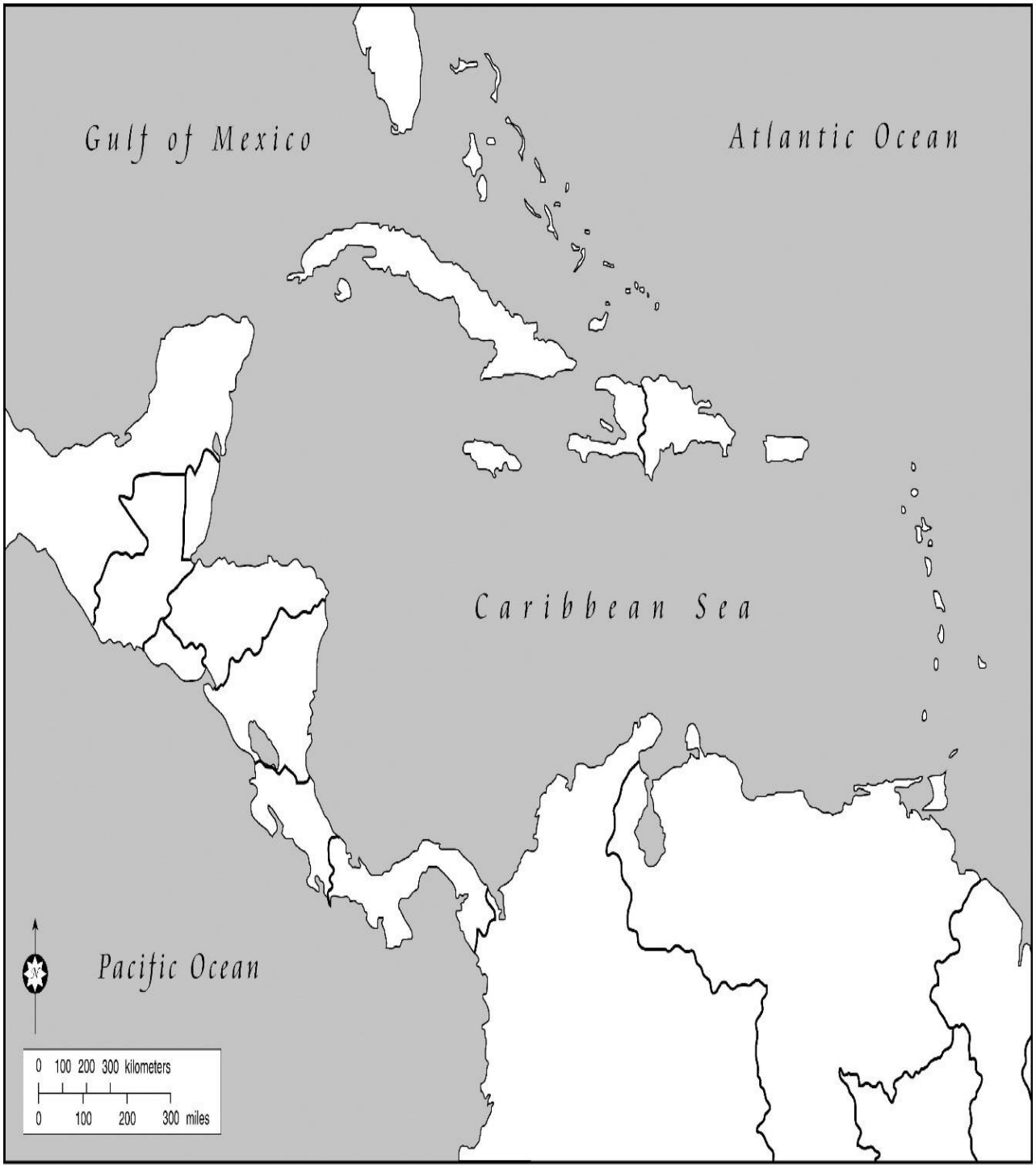

Regional Map: OCEANIA

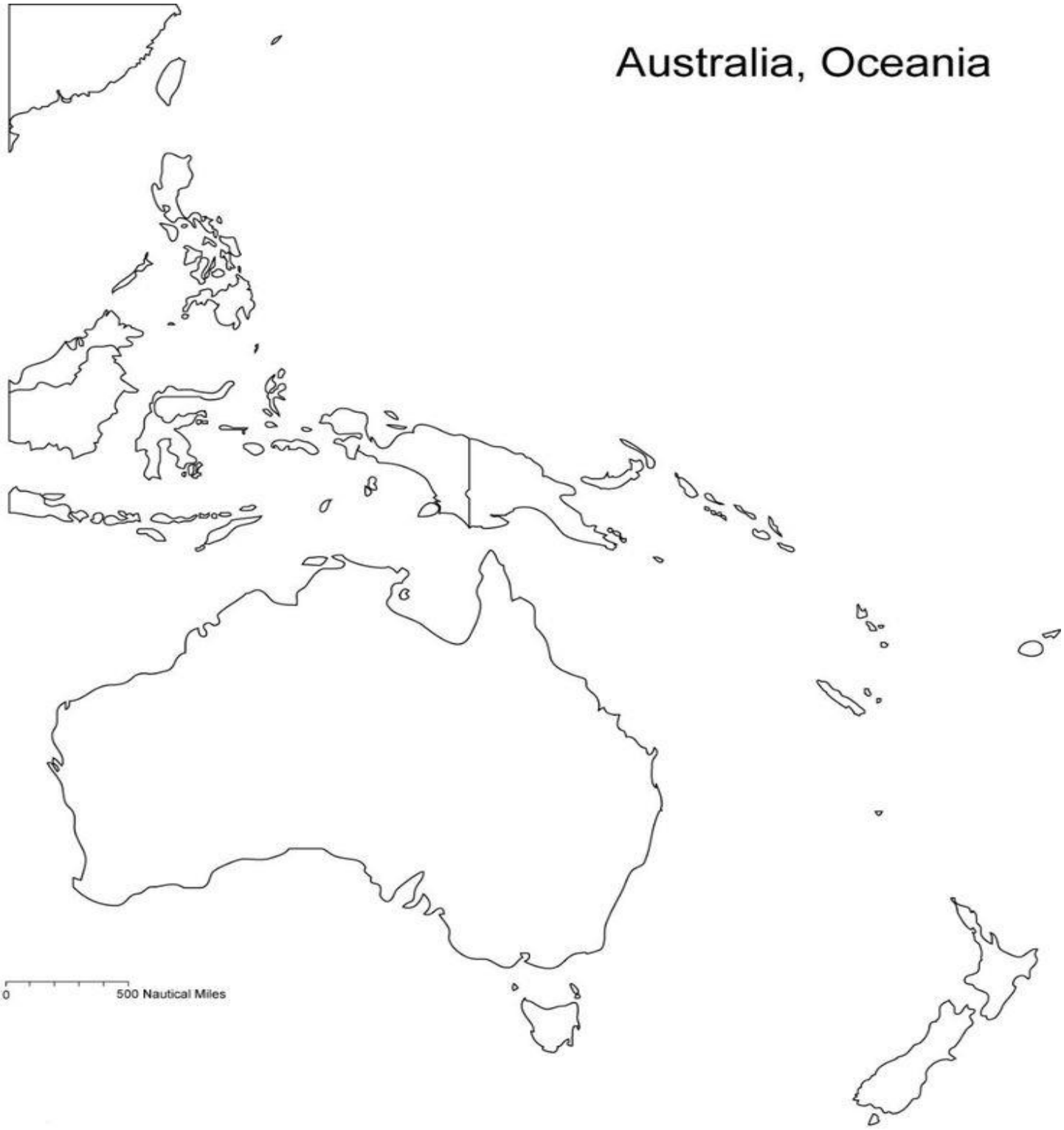

II.

- Locate/label/shade the following on the **WORLD MAP #2.**

Koppen Climate Zones (Shade)	Major World Cities	Major Mountain Ranges
☐ Tropical Humid ☐ Dry ☐ Mild Mid-Latitude ☐ Continental ☐ Polar • Highland	☐ Singapore ☐ London ☐ Mexico City ☐ Tokyo ☐ Cairo ☐ Calcutta (Kolkata) ☐ Lagos ☐ Mumbai ☐ Tehran ☐ Paris ☐ Beijing ☐ Sao Paolo ☐ Toronto ☐ Sydney ☐ Johannesburg ☐ Moscow ☐ Berlin ☐ Hong Kong ☐ Frankfurt	☐ Himalayas ☐ Alps ☐ Andes ☐ Rockies ☐ Caucasus ☐ Urals ☐ Appalachian

III.

- Locate/label/shade the following on the **WORLD MAP #3.**

Deserts	Straits and Channels	Major Bodies of Water	Major River Systems
☐ Sahara ☐ Polar ☐ Gobi ☐ Central Australian ☐ Siberian	☐ Strait of Bab El Mandeb ☐ Panama Canal ☐ Suez Canal ☐ Strait of Malacca ☐ Strait of Hormuz ☐ Bosporus and Dardanelles ☐ English Channel	☐ South China Sea ☐ Great Lakes ☐ Aral Sea ☐ Caspian Sea ☐ Red Sea ☐ Black Sea ☐ Arabian Sea ☐ Caribbean Sea ☐ Mediterranean Sea	☐ Mississippi ☐ Rhine ☐ Nile ☐ Volga ☐ Congo ☐ Yangtze ☐ Amazon ☐ Ganges ☐ Yellow

World Map #2

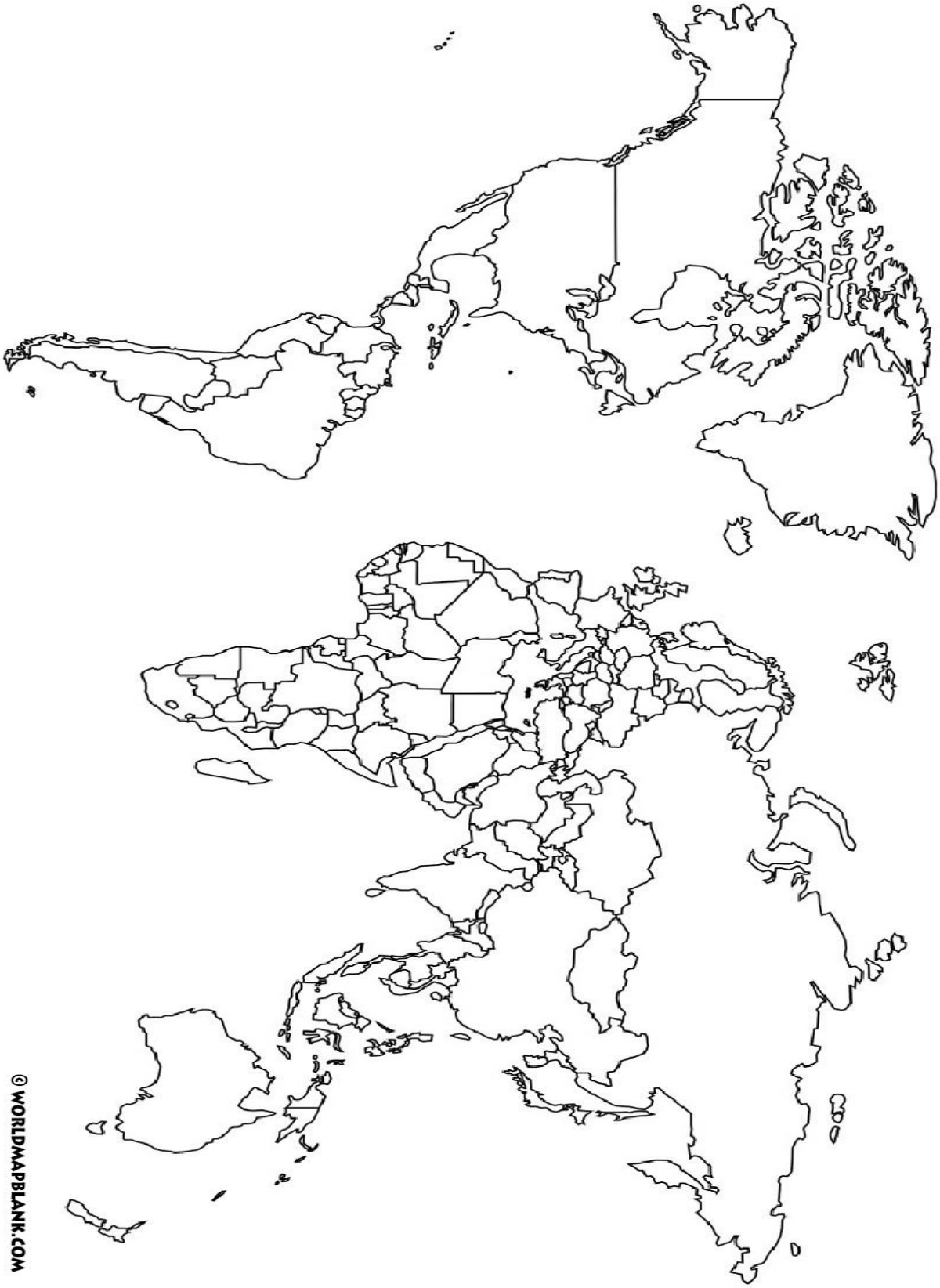

World Map #3

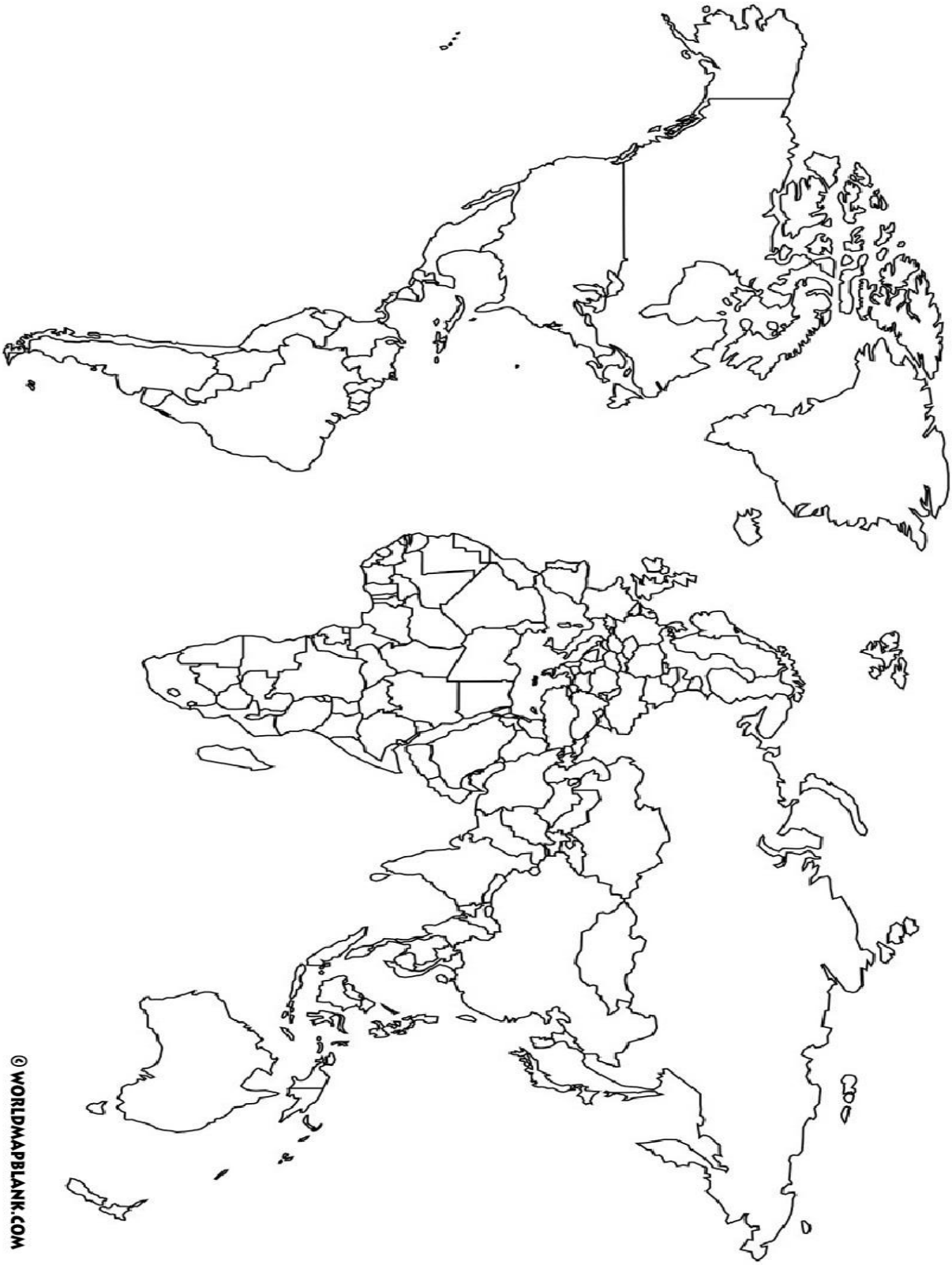

IV.

- Locate/label/shade the following on the **WORLD MAP #4.**

Brandt Line (North/South Line) Draw	**Lesser Developed Countries (LDCs) Shade**	**More Developed Countries (MDCs) Shade**	**Newly Industrialized Countries (NICs) Shade**

V.

- Choose **three (3)** countries, each from a different region. Complete a **Country Profile** for each country. (**Country Profile** templates in back of this packet.)

Helpful Websites for **Country Profiles**:

https://www.cia.gov/the-world-factbook/

https://data.un.org/en/index.html

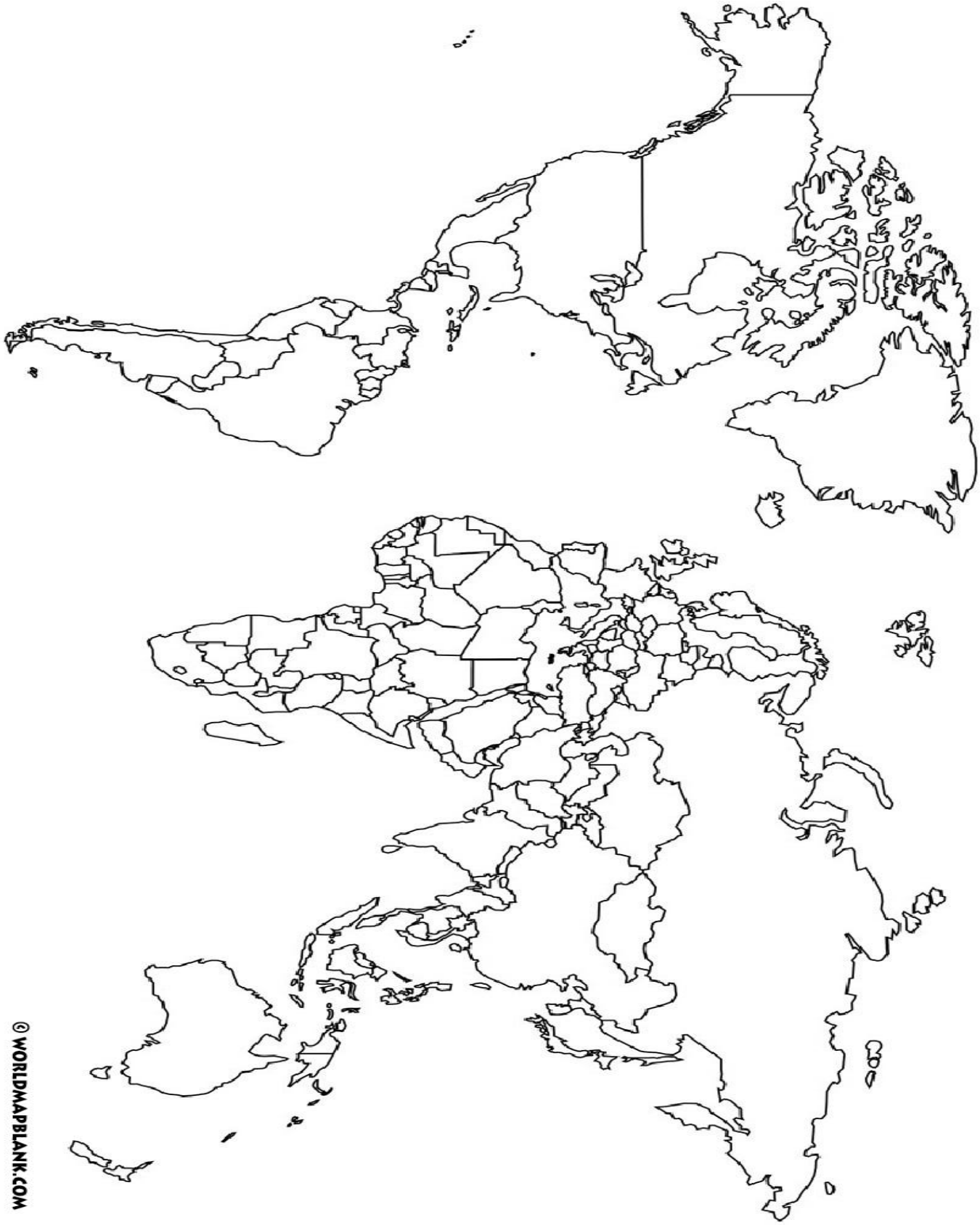

World Map #4

Country Profile: _____

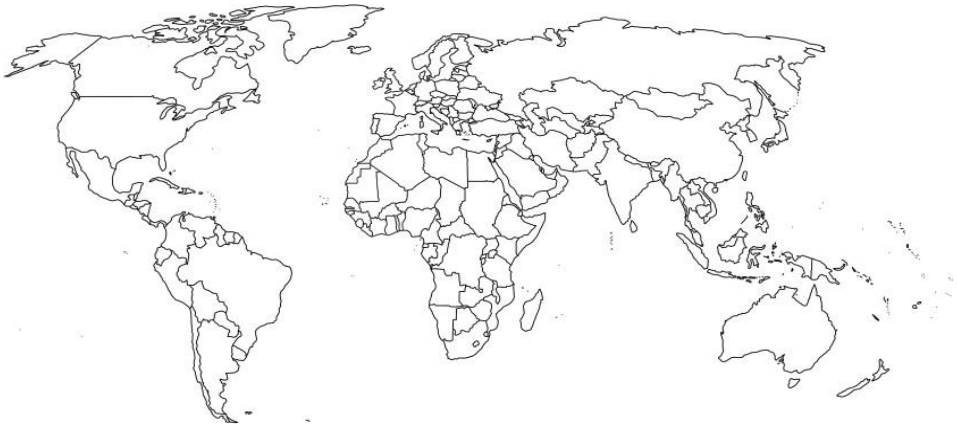

Type of Government:

Geography

World Region:

Land Area:

Arable (farmable) Land %:

Climate Regions include:

Economy

Total GDP (in $US):

GDP per capita ($US):

Population: Total is _____

% over 65 years:

% under 15 years:

Urban Population:

Literacy Rate:

Infant Mortality Rate:

Fertility Rate:

Life Expectancy:

Amount of Schooling:
M: F:

Largest Religions

1._____ ____%

2._____ ____%

3._____ ____%

Top 3 Ethnic Groups

1. _____

2. _____

3. _____

Top 3 Languages

1. _____

2. _____

3. _____

Composition of GDP by Sector

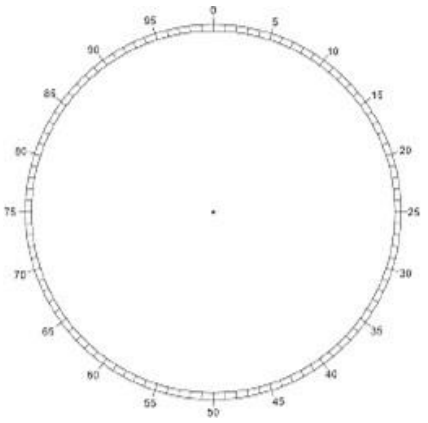

Labor Force by Sector

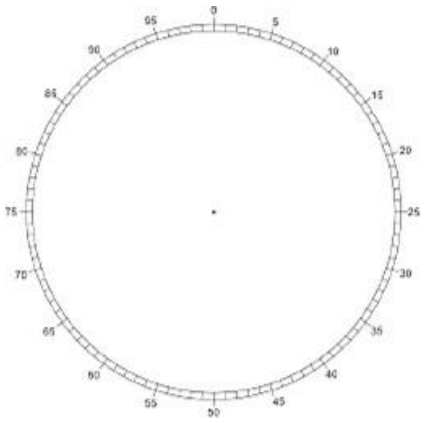

Legend ◯ Primary ◯ Secondary ◯ Tertiary

Notes:

_____

_____

_____

_____

_____

_____

_____

_____

_____

Country Profile: _____

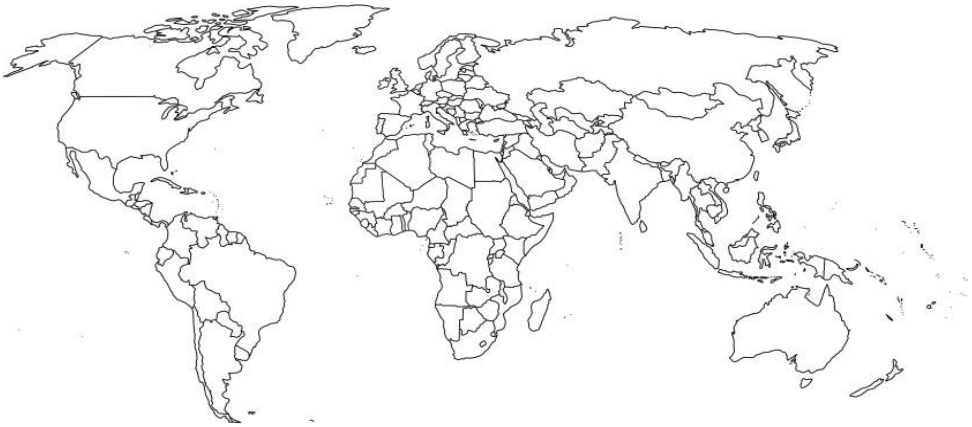

Type of Government:

Geography

World Region:

Land Area:

Arable (farmable) Land %:

Climate Regions include:

Economy

Total GDP (in $US):

GDP per capita ($US):

Population: Total is _____

% over 65 years:

% under 15 years:

Urban Population:

Literacy Rate:

Infant Mortality Rate:

Fertility Rate:

Life Expectancy:

Amount of Schooling:
M: F:

Largest Religions

1._____ ____%

2._____ ____%

3._____ ____%

Top 3 Ethnic Groups

1. _____

2. _____

3. _____

Top 3 Languages

1. _____

2. _____

3. _____

Composition of GDP by Sector

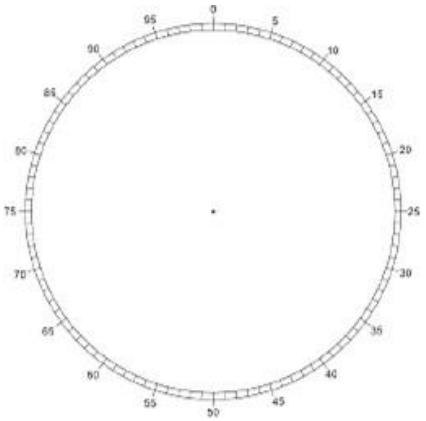

Labor Force by Sector

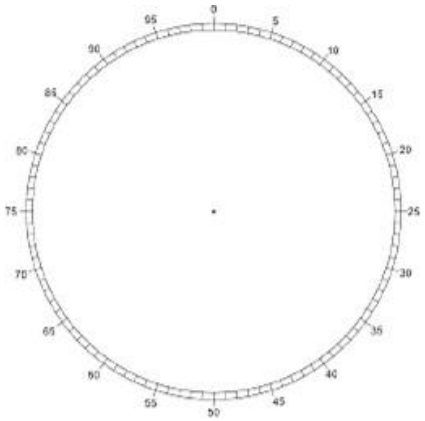

Legend ◯ Primary ◯ Secondary ◯ Tertiary

Notes:

_____

_____

_____

_____

_____

_____

_____

_____

_____

Country Profile: _____

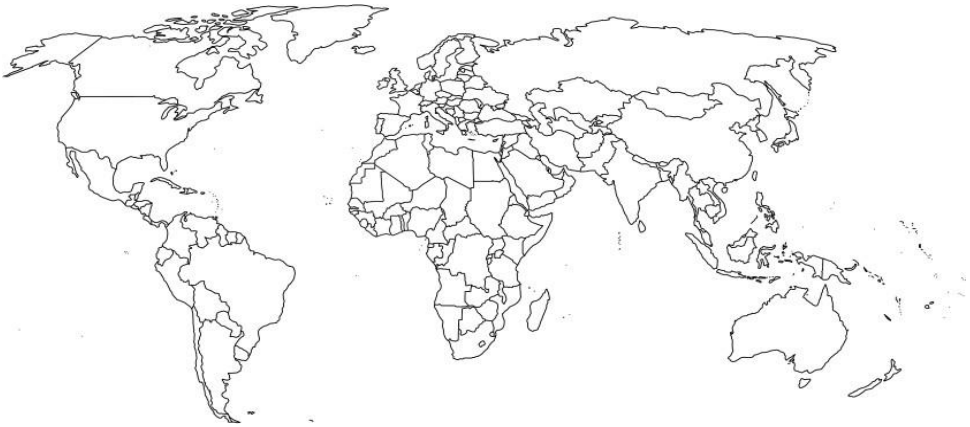

Type of Government:

Geography

World Region:

Land Area:

Arable (farmable) Land %:

Climate Regions include:

Economy

Total GDP (in $US):

GDP per capita ($US):

Population: Total is _____.

% over 65 years:

% under 15 years:

Urban Population:

Literacy Rate:

Infant Mortality Rate:

Fertility Rate:

Life Expectancy:

Amount of Schooling:
M: F:

Largest Religions

1._____ ____%

2._____ ____%

3._____ ____%

Top 3 Ethnic Groups

1. _____

2. _____

3. _____

Top 3 Languages

1. _____

2. _____

3. _____

Composition of GDP by Sector

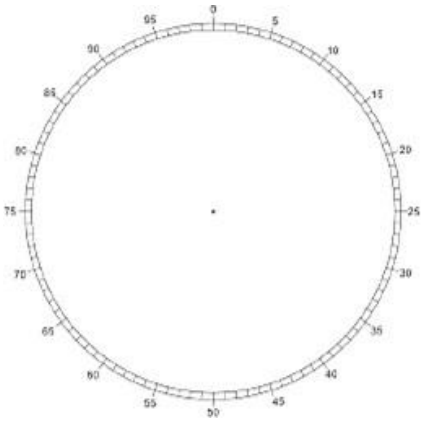

Labor Force by Sector

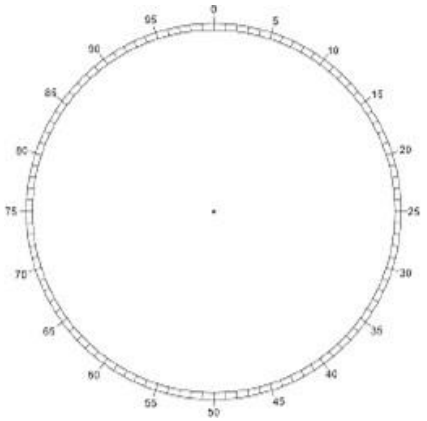

Legend ◯ Primary ◯ Secondary ◯ Tertiary

Notes:

_____

_____

_____

_____

_____

_____

_____

_____

_____